Measure Inches
Wholes Length, Whole Start
Math Worksheet 1

Name:_____

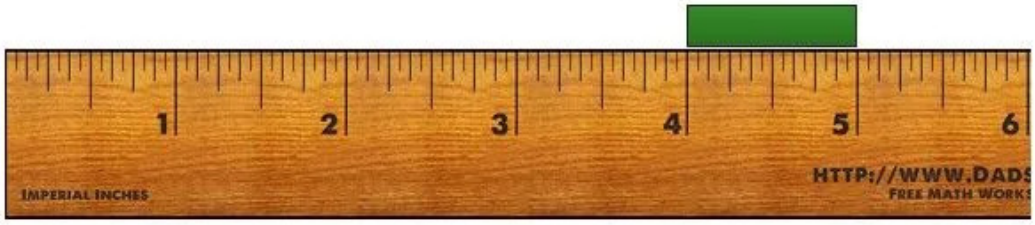

Can you measure the length of the bar?

5 in - 4 in =

1 in

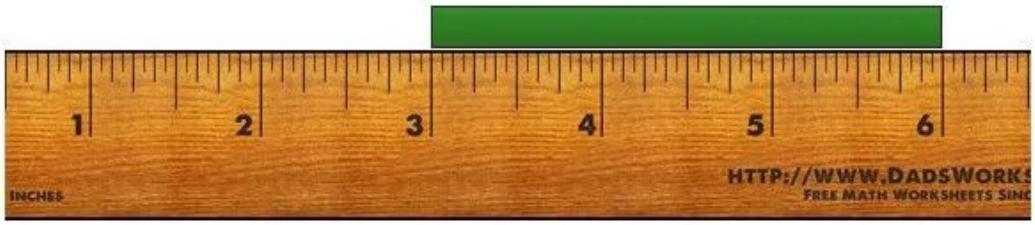

6 in - 3 in =

3 in

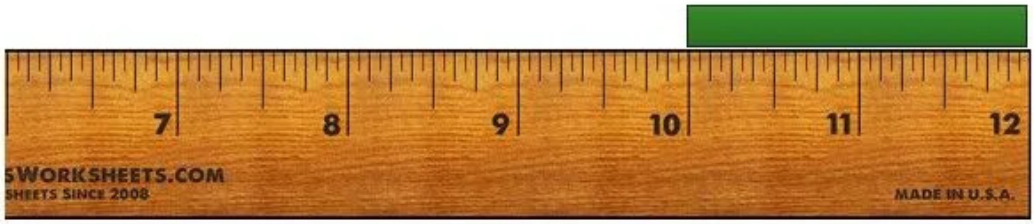

12 in - 10 in =

2 in

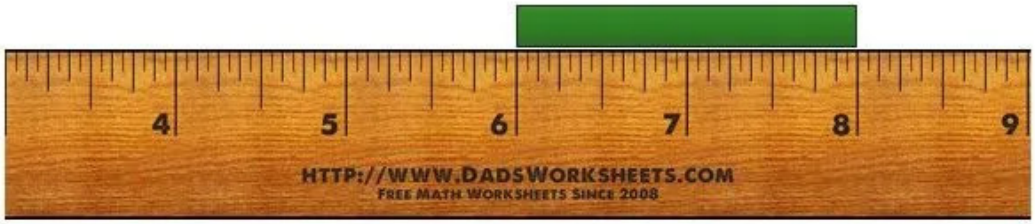

8 in - 6 in =

2 in

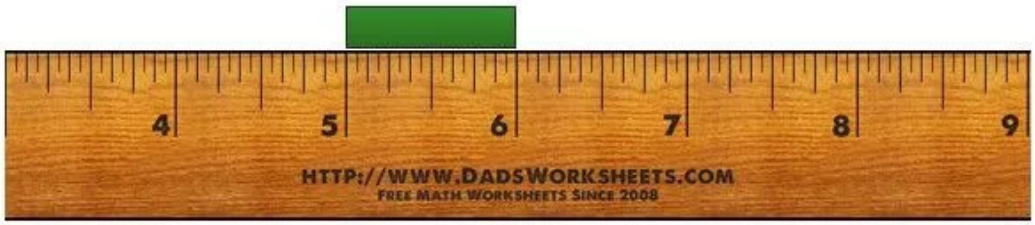

6 in - 5 in =

1 in

© 2008-2016 DadsWorksheets.com
These **Math Worksheets** are provided free for personal or classroom use.

DadsWorksheets.com

Name: ..... Date: .....

MATH MONKS

Measuring Length Worksheet

Measure the length of each bar and answer accordingly.

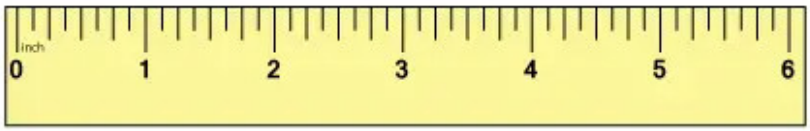

[a] Bar A _____ inches

Bar B _____ inches

About how many inches longer is B than A ? _____ inches

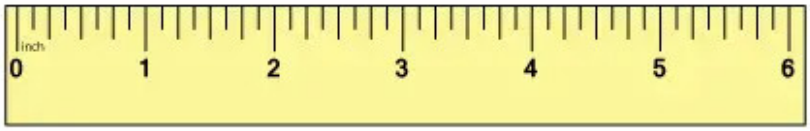

[b] Bar C _____ inches

Bar D _____ inches

About how many inches longer is D than C ? _____ inches

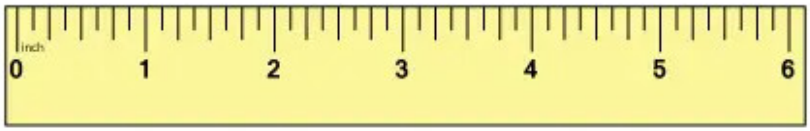

[c] Bar K _____ inches

Bar L _____ inches

Bar M _____ inches

About how many inches longer is L than K ? _____ inches

About how many inches shorter is M than L ? _____ inches

Name:

Date:

READING A RULER

How many cm does the arrow show?

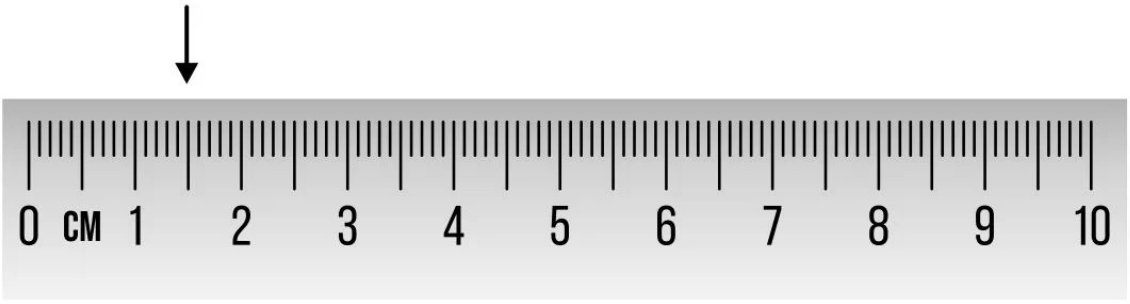

_____CM

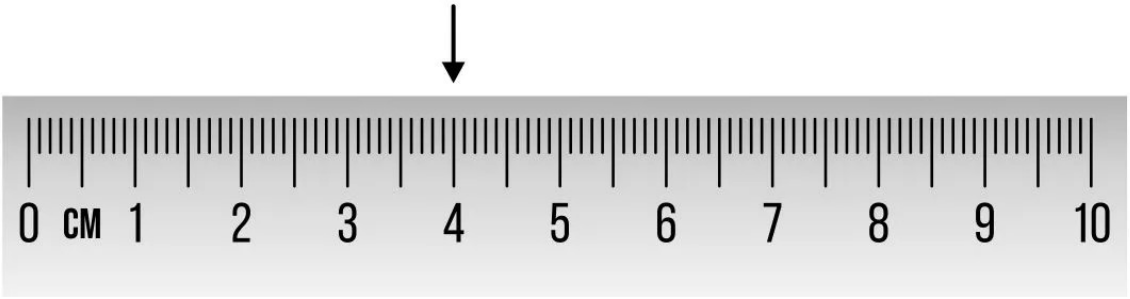

_____CM

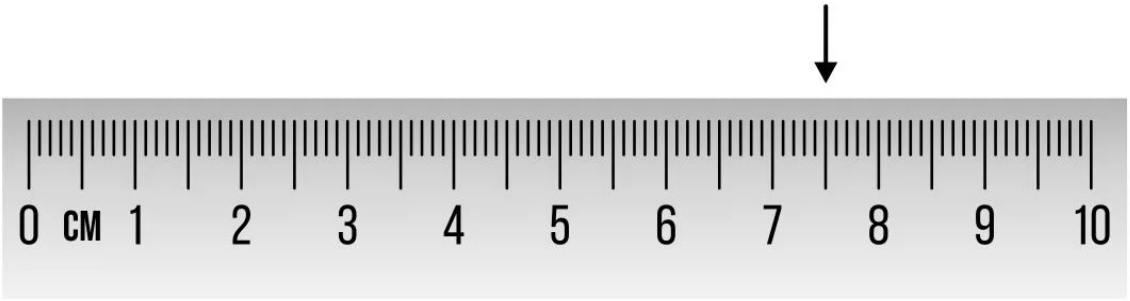

_____CM

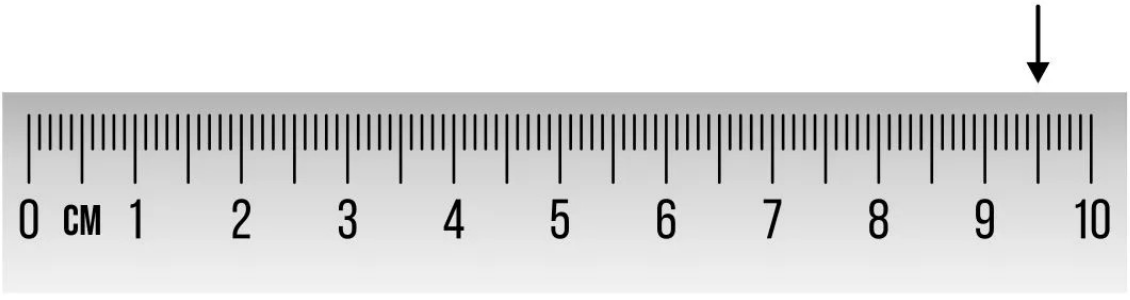

_____CM

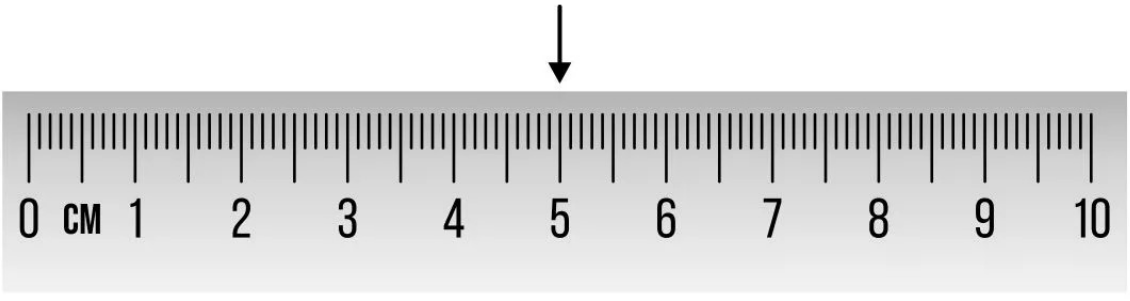

_____CM

Measuring with a Ruler Worksheet

Name: _____

3 **Using a ruler to measure length**

Measuring with a Ruler

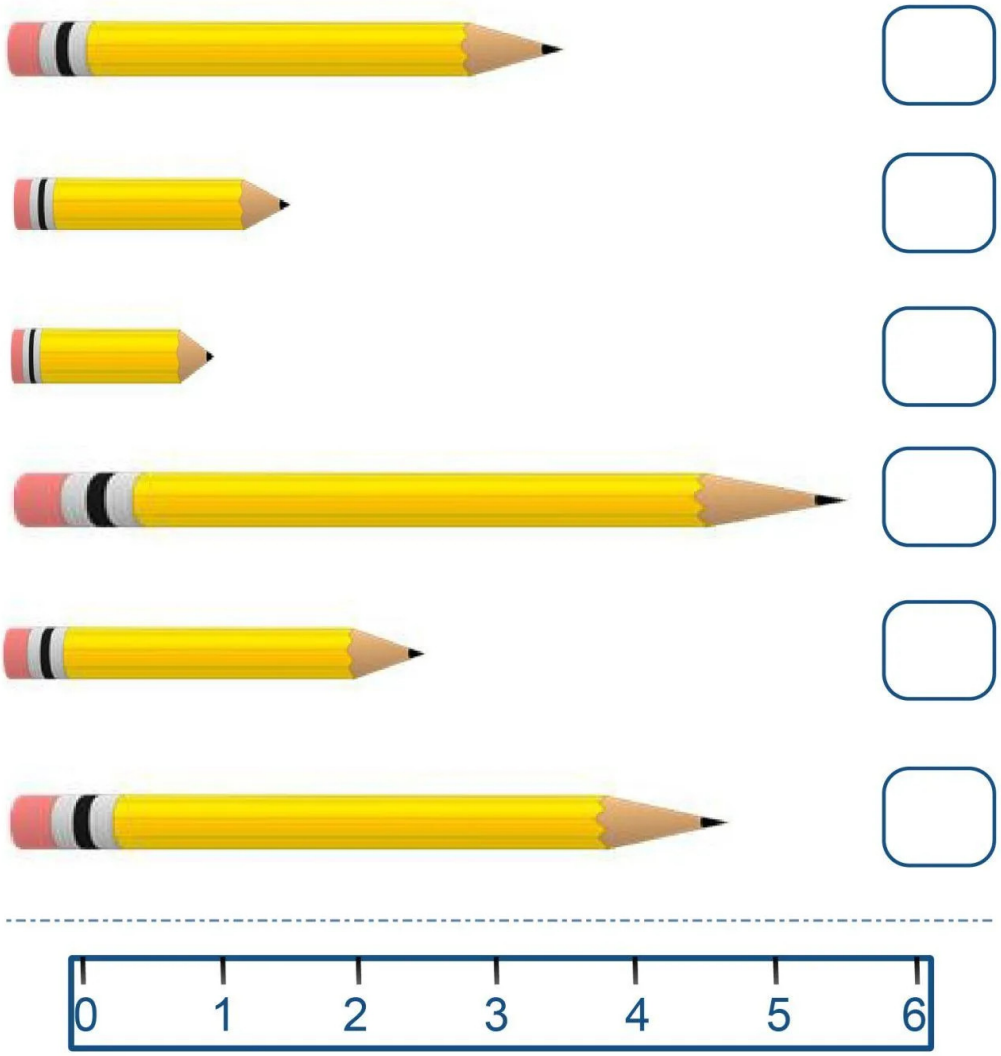

Cut out the ruler and measure the length of each pencil.

MEASURING

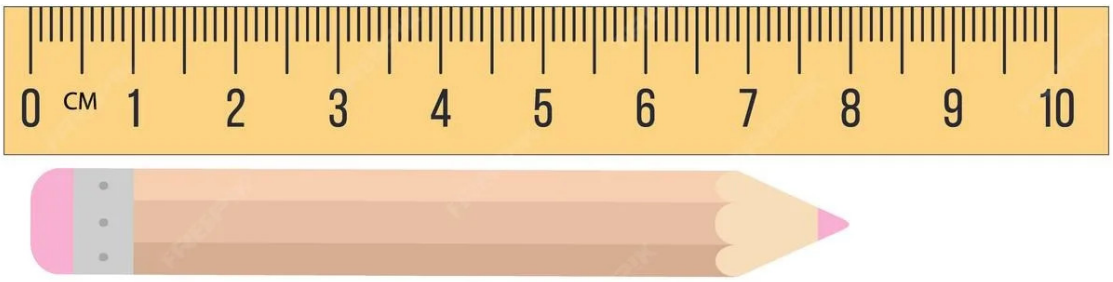
0 CM 1 2 3 4 5 6 7 8 9 10

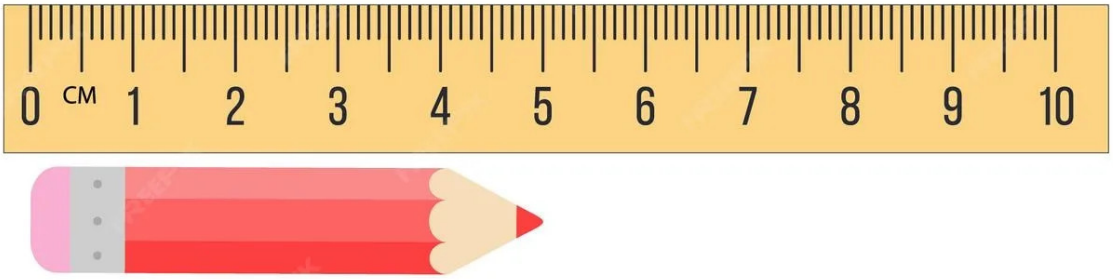
0 CM 1 2 3 4 5 6 7 8 9 10

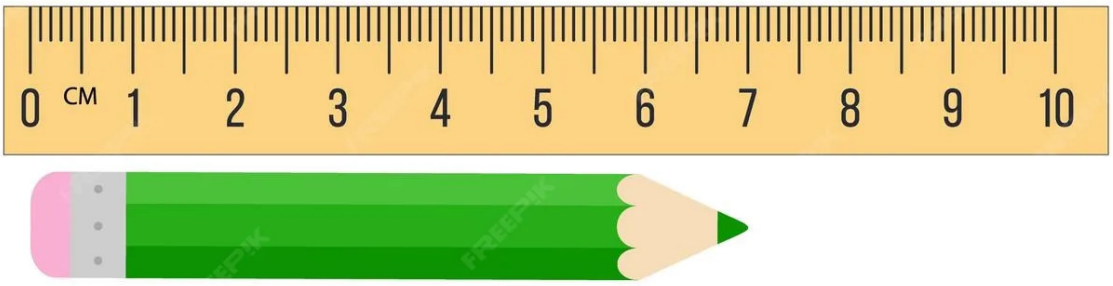
0 CM 1 2 3 4 5 6 7 8 9 10

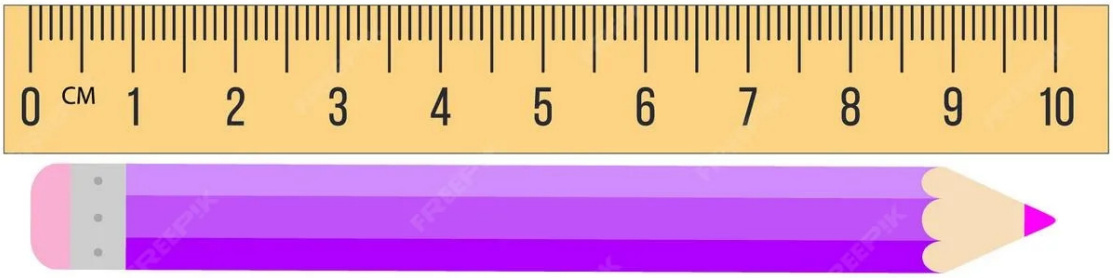
0 CM 1 2 3 4 5 6 7 8 9 10

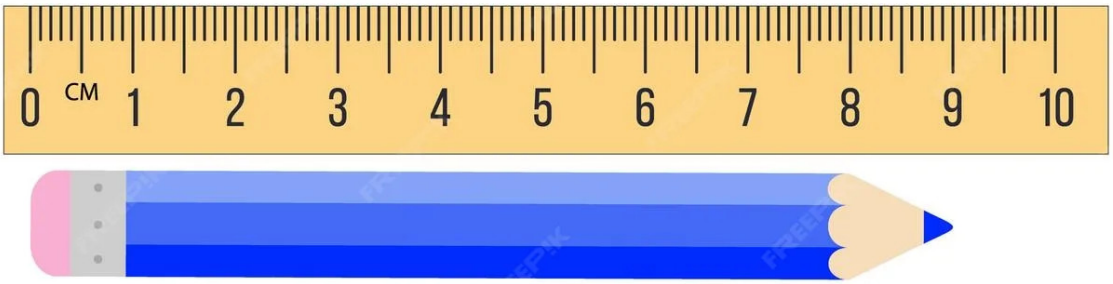
0 CM 1 2 3 4 5 6 7 8 9 10

Name:

Date:

Measure the Length

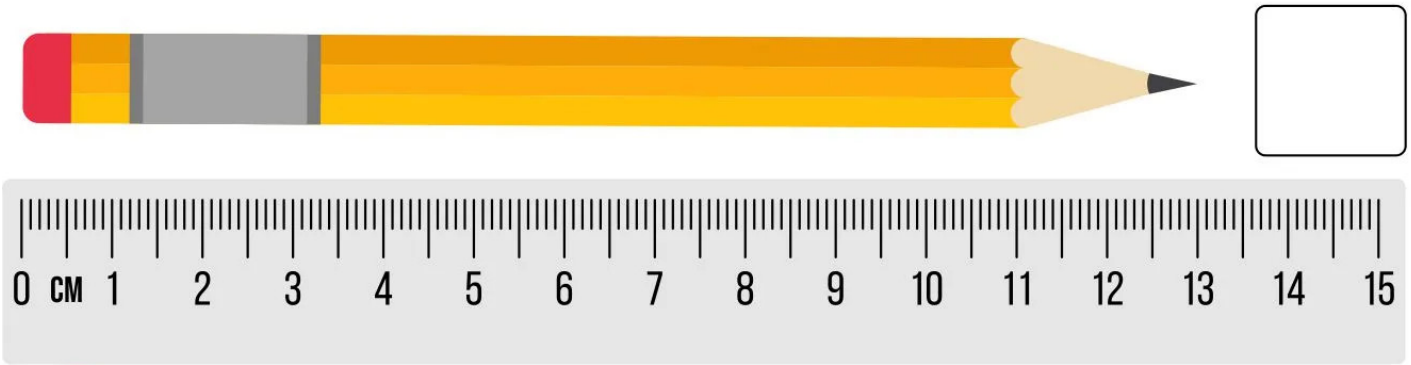

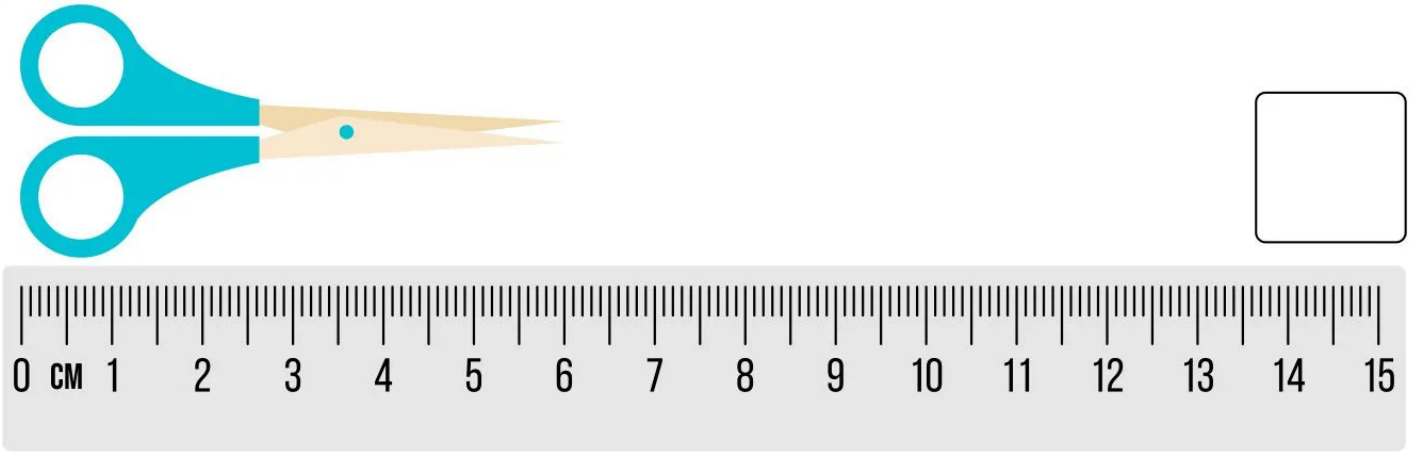

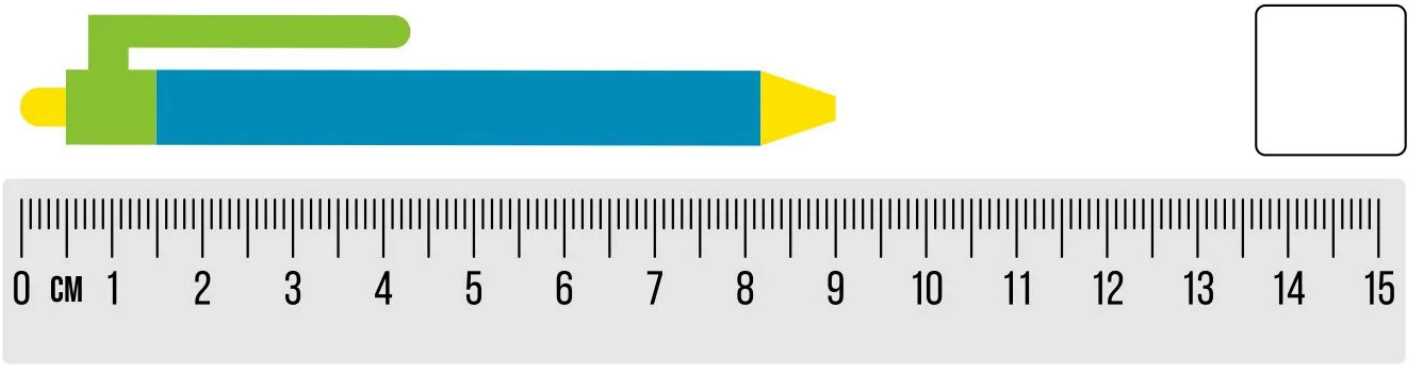

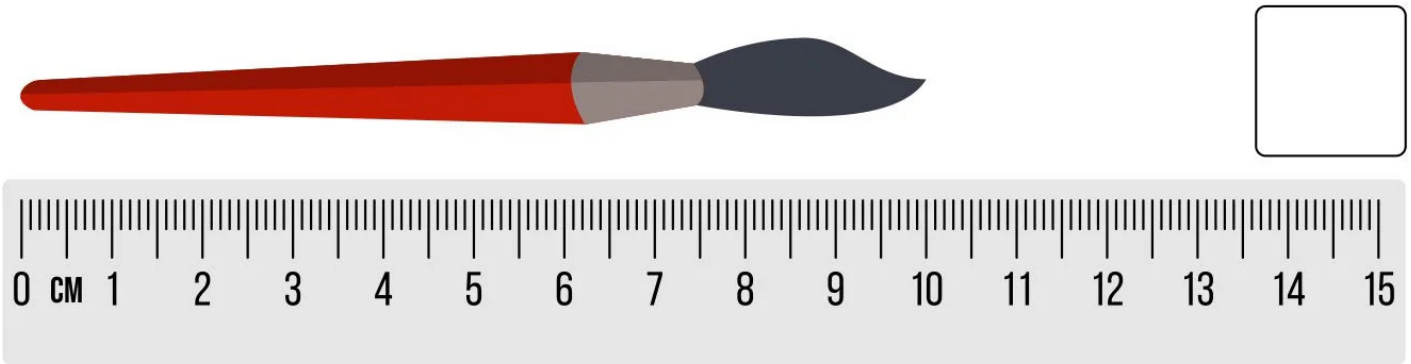

Mark the end points of the object on the given ruler and find its length.

Name: Class: Date:

measuring with ruler

Read on the ruler the length of the line and write the length next to the ruler.

The length is:

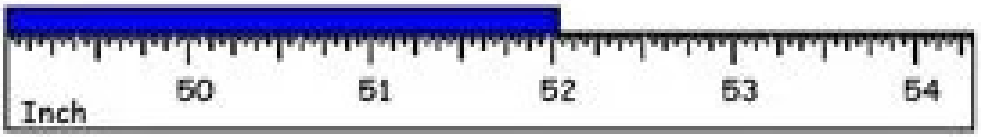

_____

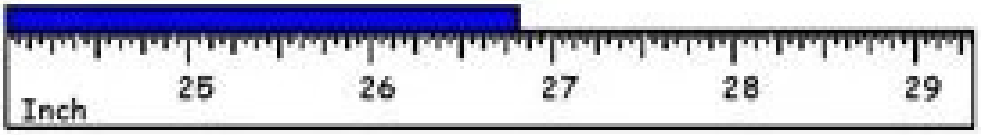

_____

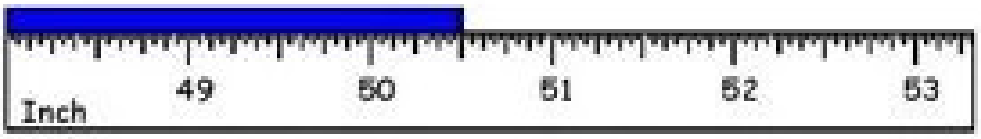

_____

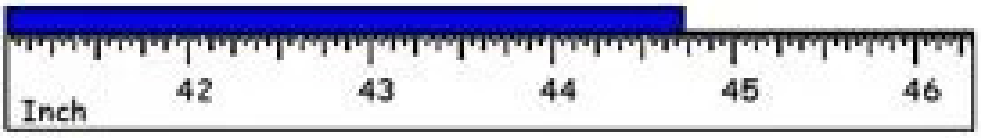

_____

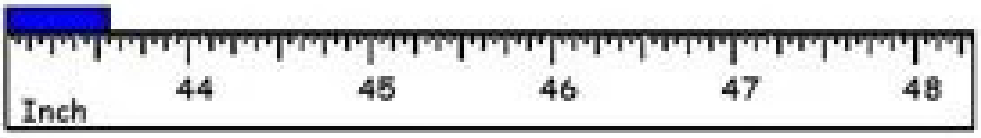

_____

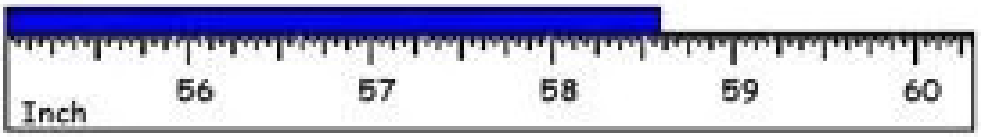

_____

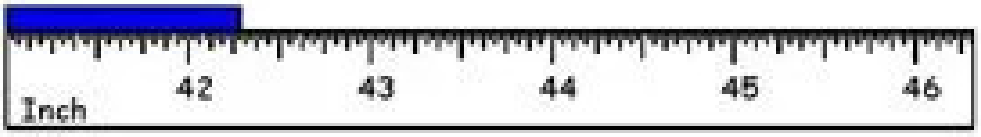

_____

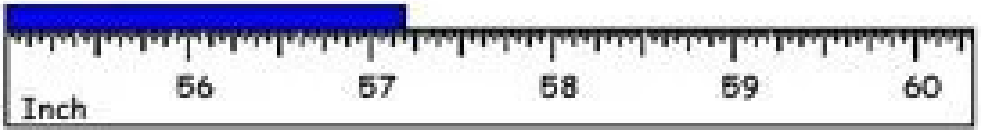

_____

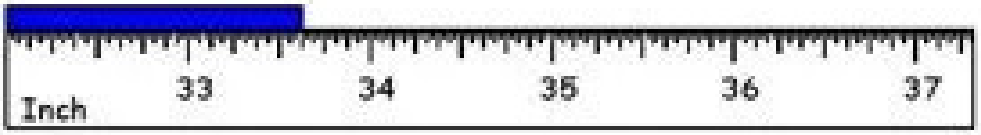

_____

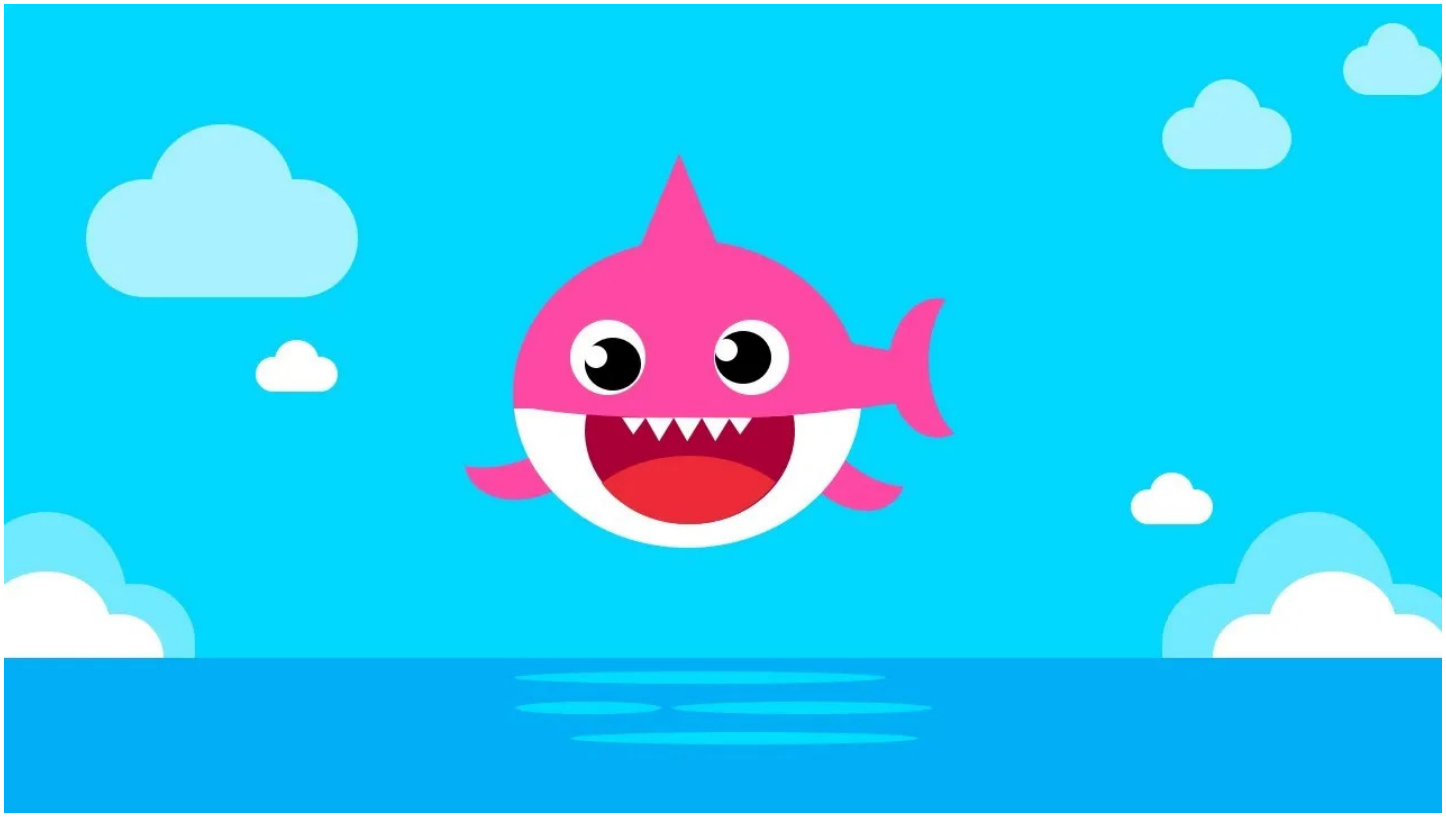

Name: Class: Date:

measuring with ruler

Read on the ruler the length of the line and write the length next to the ruler.

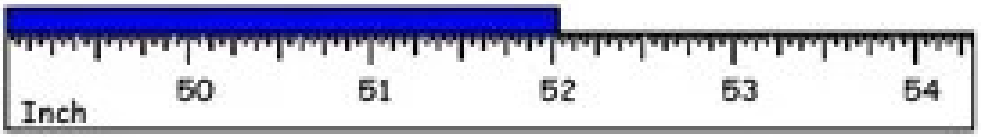

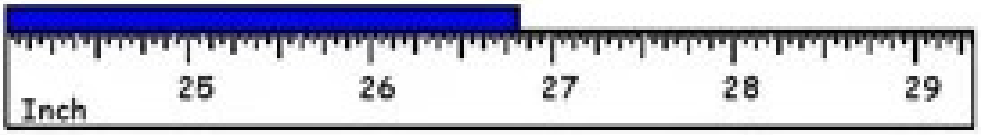

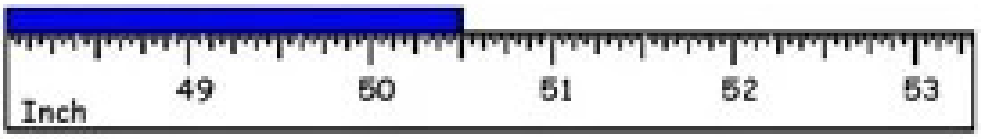

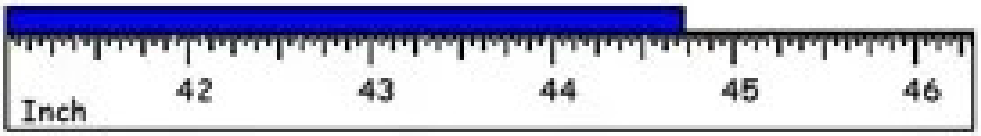

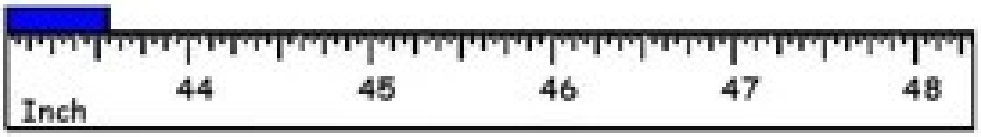

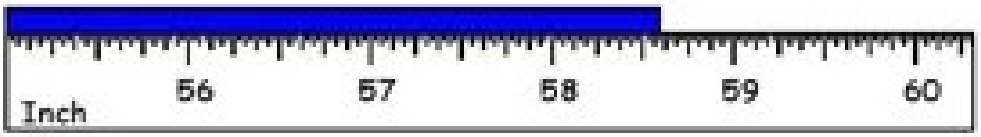

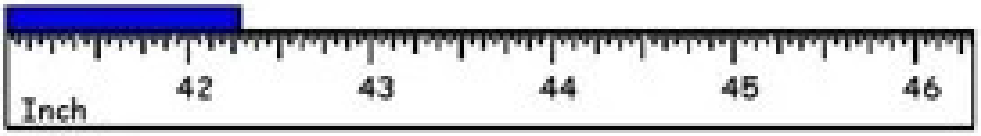

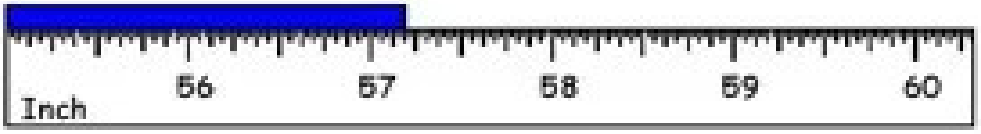

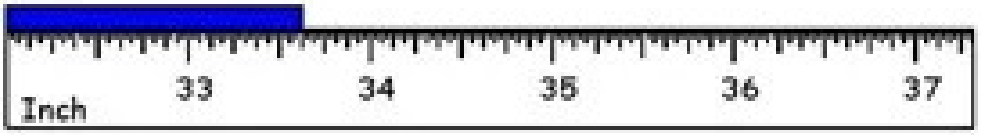

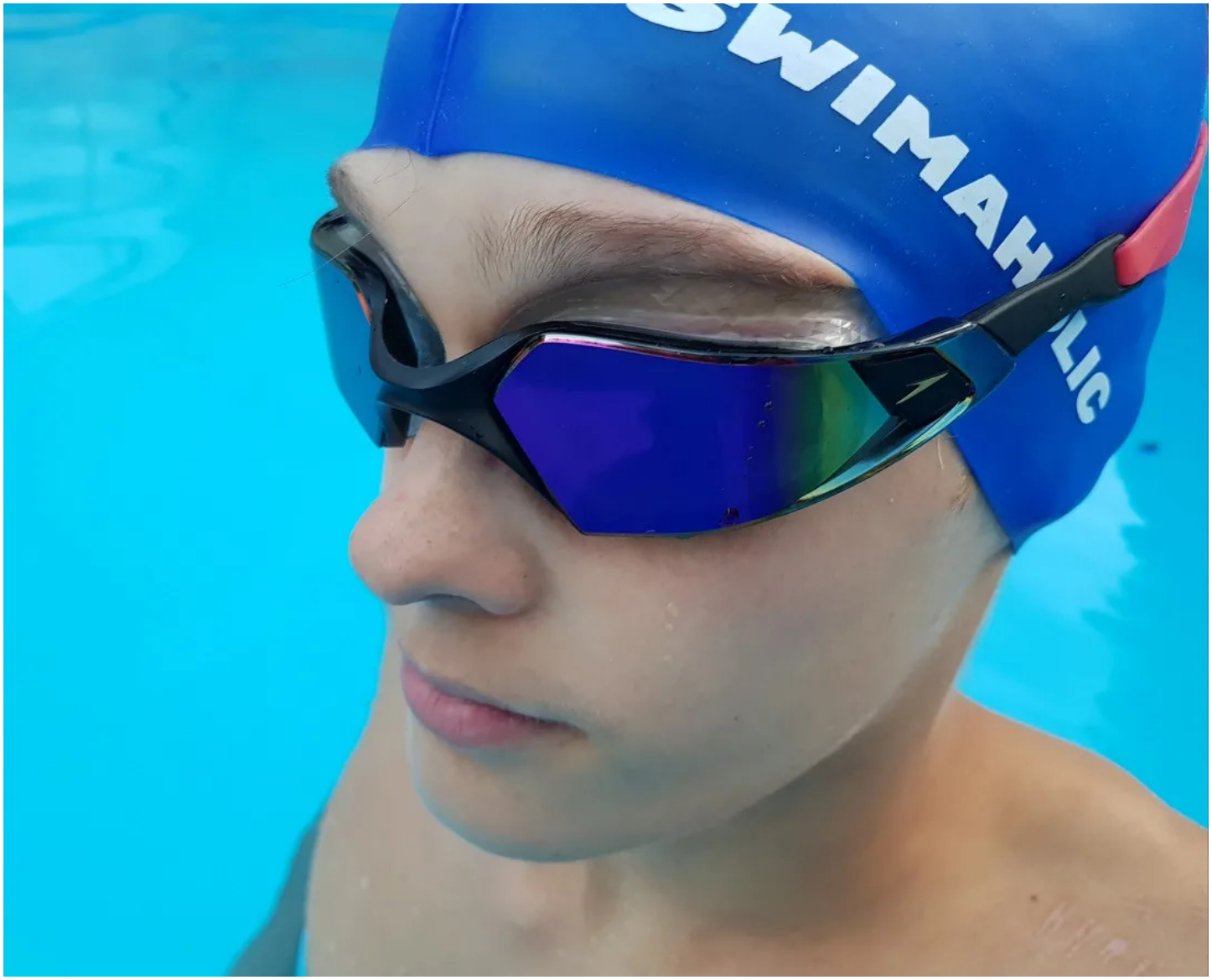

The length is:

SWIMAH
LIC

UCA

TIPOS DE LÍNEA

FORMA	RECTAS	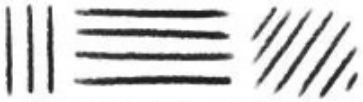
	CURVAS	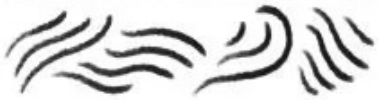
	QUEBRADAS	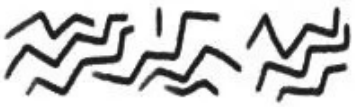
DISPOSICIÓN	HORIZONTALES	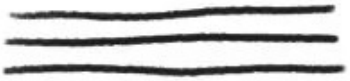
	VERTICALES	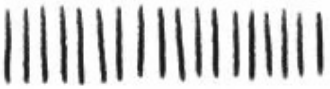
	OBLICUAS	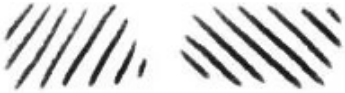
GROSOR	FINA	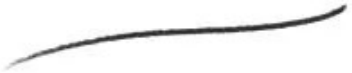
	GRUESA	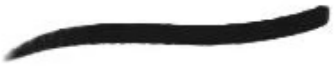
VARIACIÓN DEL GROSOR	UNIFORME	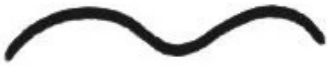
	CALIGRÁFICO	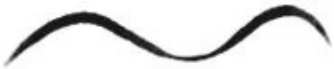

www.edu-games.org

Free educational worksheets

measuring with ruler

Read on the ruler the length of the line and write the length next to the ruler.

The length is:

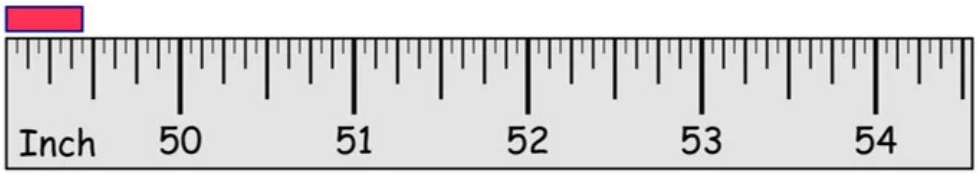

_____

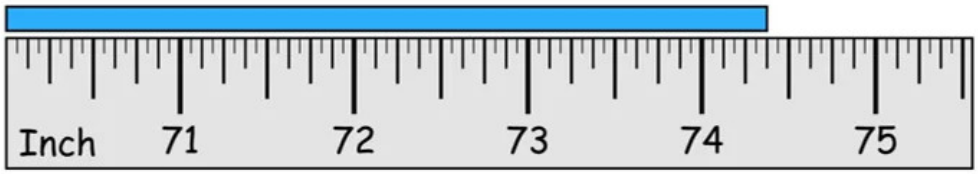

_____

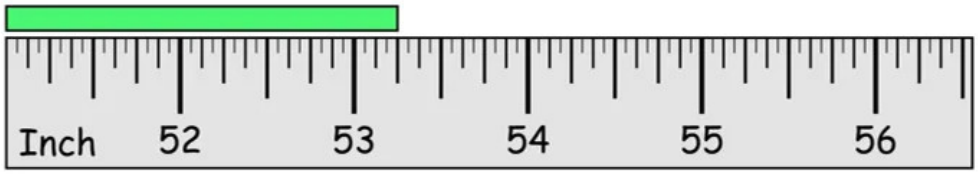

_____

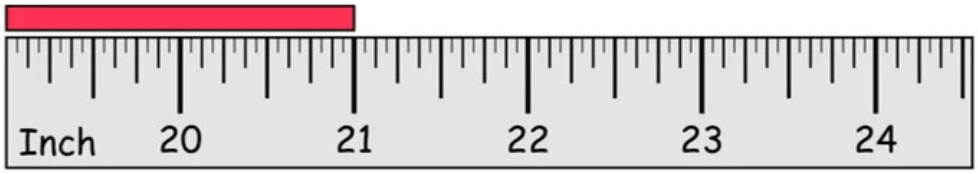

_____

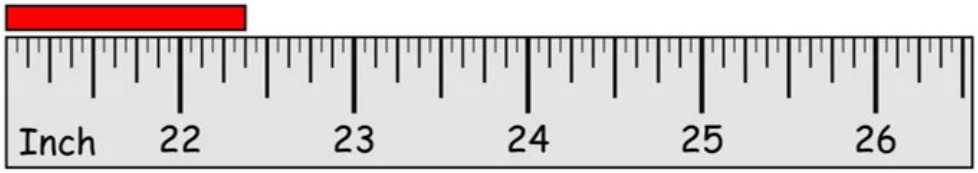

_____

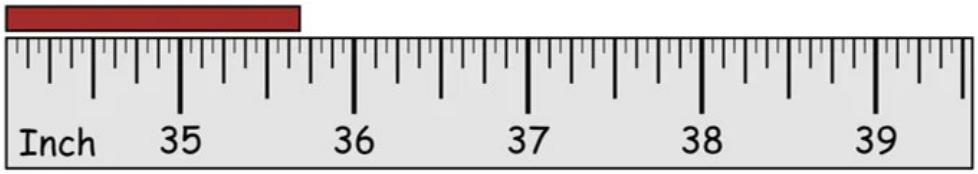

_____

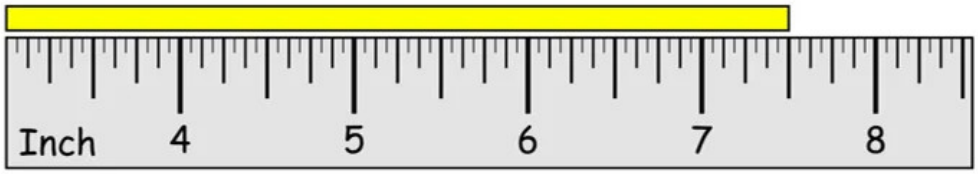

_____

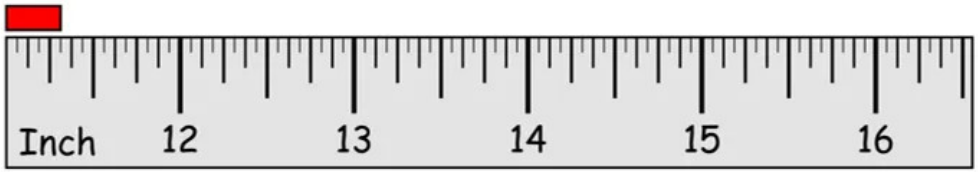

_____

Name: _____

Measurement

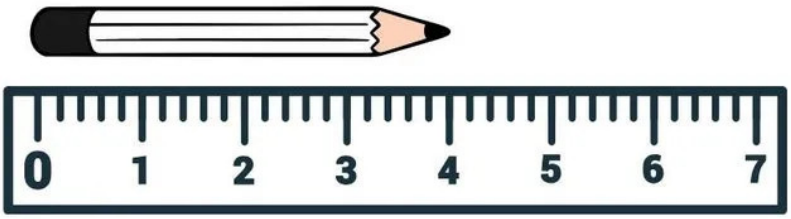

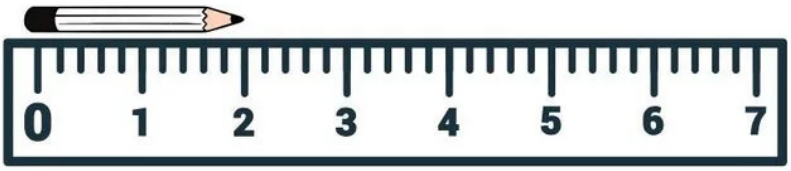

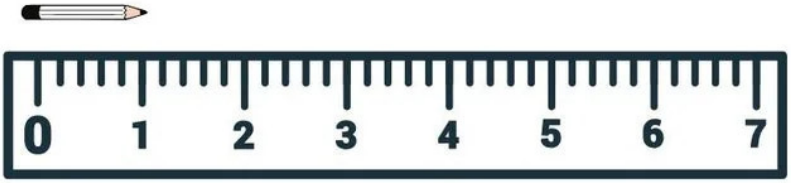

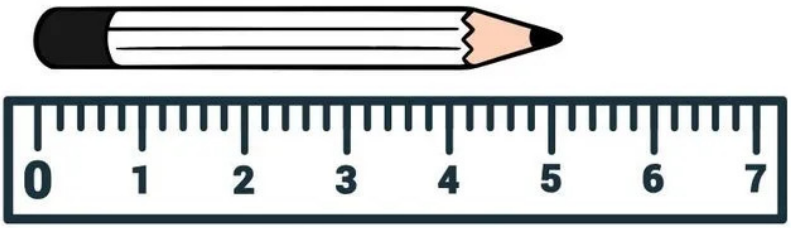

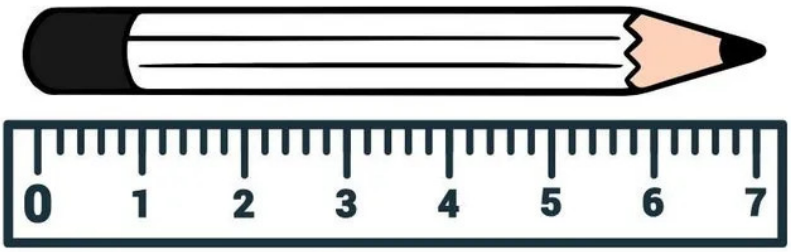

Measure the length of each pencil and write it in the box.

Measuring with a Ruler Worksheet

Name: _____

1 Measuring length

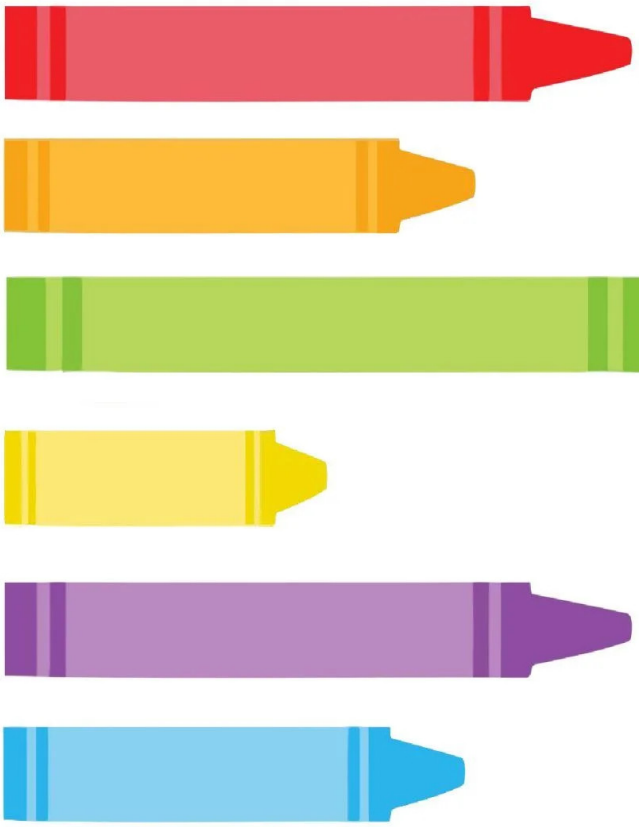

Measuring with a Ruler

Using the ruler, measure the following crayons and circle the longest crayon.

_____ inches

_____ inches

_____ inches

_____ inches

_____ inches

_____ inches

---------- Cut along this line ----------

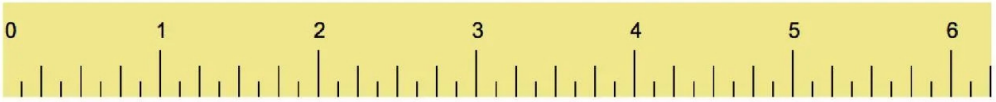